UNIVERSITY OF CAMBRIDGE INTERNATIONAL EXAMINATIONS
General Certificate of Education Ordinary Level

DESIGN AND TECHNOLOGY **6043/01**

Paper 1 Technology **October/November 2009**

2 hours 30 minutes

Additional Materials: Answer Booklet/Paper
Plain paper
Sketching equipment

7039296663

READ THESE INSTRUCTIONS FIRST

Write your Centre number, candidate number and name on all the work you hand in.
Write in dark blue or black pen.
You may use a soft pencil for any diagrams, graphs or rough working.
Do not use staples, paper-clips, highlighters, glue or correction fluid.

Part A
Answer **all** questions.

Part B
Answer **four** questions.
Answer **one** question from Section 1, **two** questions from Section 2, and **one** other question from either Section.

Use sketches where appropriate to help answer any question.
You are advised to spend no longer than 45 minutes on Part A and 1 hour 45 minutes on Part B.
At the end of the examination, fasten all your work securely together.
The number of marks is given in brackets [ ] at the end of each question or part question.

This document consists of **11** printed pages and **1** blank page.

IB09 11_6043_01/2RP
© UCLES 2009

Part A

You are advised to spend no more than 45 minutes on this part.

Attempt **all** questions.

1 State **two** simple workshop tests that would help to identify a plastic. [2]

2

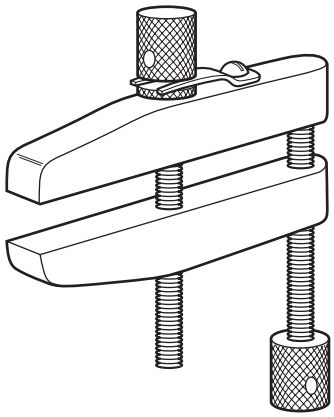

Fig. 1

Fig. 1 shows a metalworking device.

(a) Name the device.

(b) Explain its use. [2]

3 What is meant by the term 'K.D. fitting' when applied to furniture? [2]

4

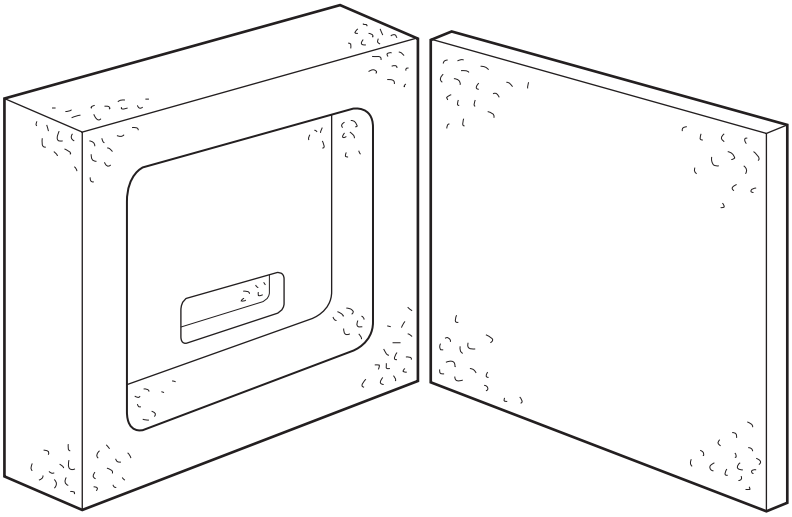

Fig. 2

Fig. 2 shows the expanded polystyrene packaging for an electrical component.

State **two** reasons why expanded polystyrene has been chosen. [2]

© UCLES 2009

5 State how the shape is formed in the following processes.

(a) laminating

(b) blow moulding

(c) casting [3]

6 Sketch the following fittings.

(a) hexagonal bolt

(b) butt hinge [4]

7

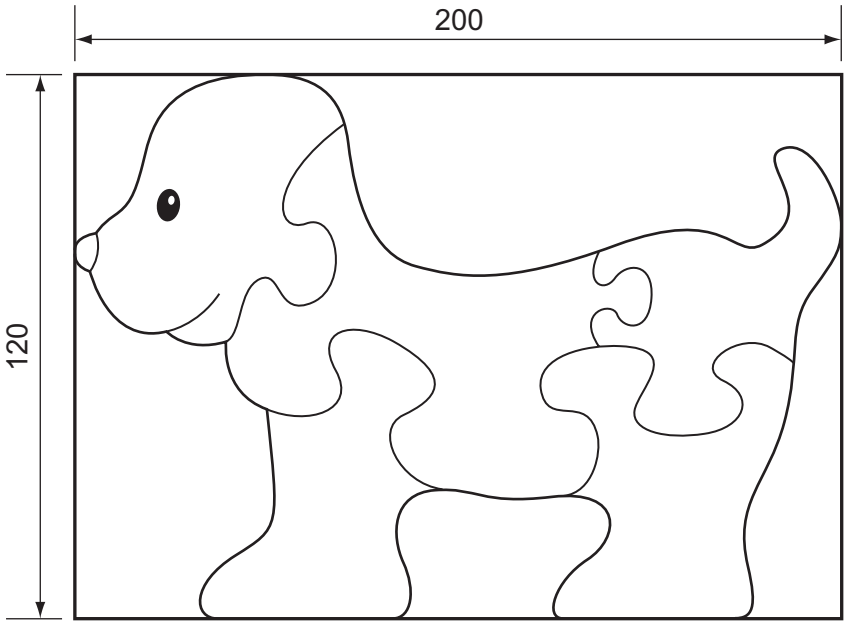

Fig. 3

Fig. 3 shows details of a plywood puzzle ready for cutting.

(a) Name a saw that could be used for cutting out the shape and give a reason for your choice.

(b) What action should be taken to prevent the plywood splintering? [4]

8 Give **two** reasons why melamine is used for decorative kitchen surfaces. [2]

9 State **three** adhesives used for joining wood. [3]

10 Explain briefly the term ‘swarf’ and state how it can be dangerous. [3]

Part B

You are advised to spend at least 1 hour 45 minutes on this part of the examination.

Attempt **four questions** including **one** from Section 1, **two** from Section 2 and **one** further question from either section.

All questions carry equal marks.

Section 1 - Tools and Materials

11

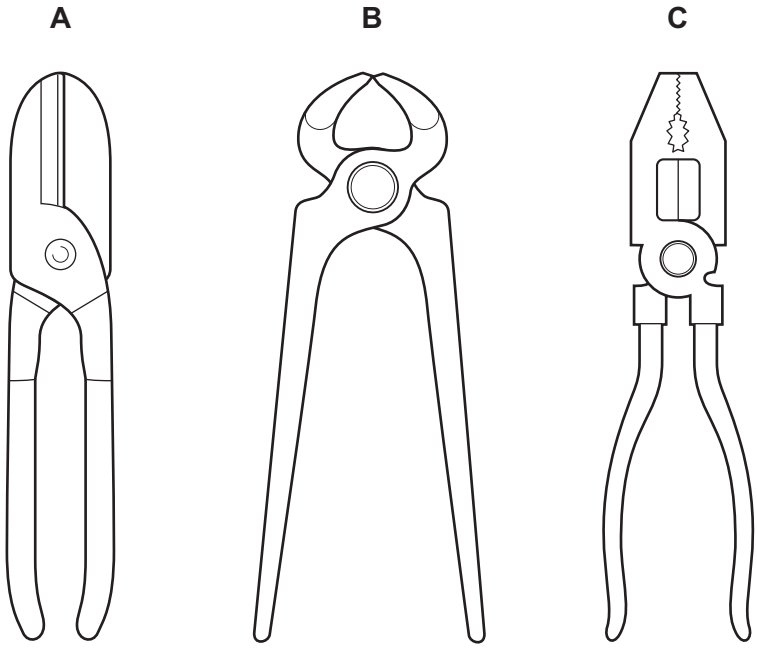

Fig. 4

Three common hand tools are shown in Fig. 4.

(a) Name and state a use for each tool. [6]

(b) Explain:

(i) why tool **A** is limited in its use;

(ii) how tool **B** uses leverage;

(iii) why tool **C** can be called multi purpose. [6]

(c) Sketch the following and explain the purpose of each.

(i) a pair of forge tongs

(ii) a tap wrench [5]

© UCLES 2009

12 Abrasives have an important role to play in the craft workshop.

(a) What is the purpose of using abrasives when finishing work? [2]

(b) State which abrasives would be used for finishing a project made from:

(i) pine;

(ii) copper;

(iii) acrylic. [3]

(c) Show, by means of sketches how the following help when finishing a surface or edge with an abrasive.

(i) a file

(ii) a wooden block [6]

(d) Abrasives help to maintain tools.

Explain, with the aid of sketches, how abrasives could restore the following tools:

(i) a blunt chisel blade;

(ii) a chipped screwdriver blade. [6]

13

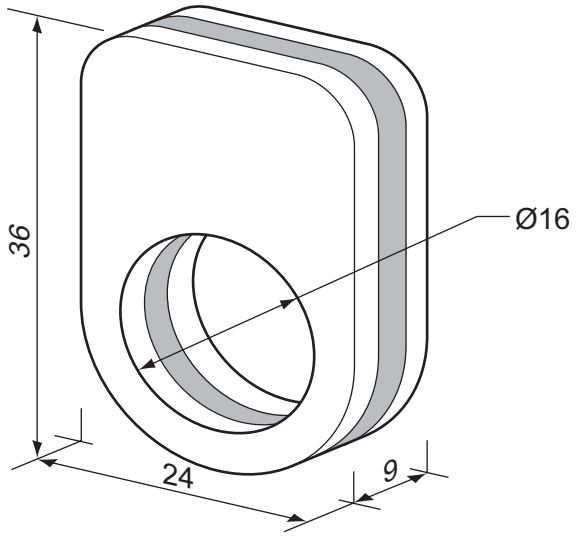

Fig. 5

The design for a laminated finger ring is shown in Fig. 5.

(a) From each of the material groups given below, suggest a specific material that would be suitable for the two outer laminations. In each case, give reasons.

(i) metal

(ii) plastic

(iii) wood [6]

(b) Choose **one** of the specific materials you have named in answer to part **(a)** and suggest a contrasting material for the centre lamination.

Name and sketch the tools and equipment that would be used to:

(i) join the three parts together;

(ii) hold and drill the finger hole;

(iii) cut out the outside shape. [11]

Section 2 - Processes

14

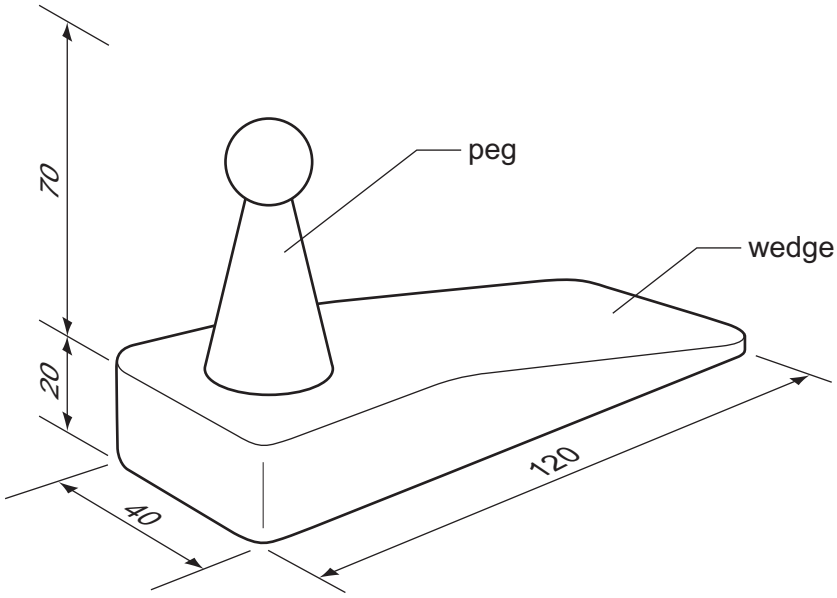

Fig. 6

Fig. 6 shows the outline design for a door stop.

(a) Suggest a suitable material for the door stop and give a reason for your choice. [2]

(b) Using the material chosen in **(a)**, describe the process of making the door stop. [8]

(c) The peg is to be decorated.

(i) Show, by means of a sketch, a design that could be applied to the peg. [2]

(ii) Describe in detail how the design may be applied to the surface of the peg. [5]

15 A knowledge of how materials may be joined is important when designing products.

Choose **two** of the following processes and, using notes and sketches, describe how they are carried out.

(a)

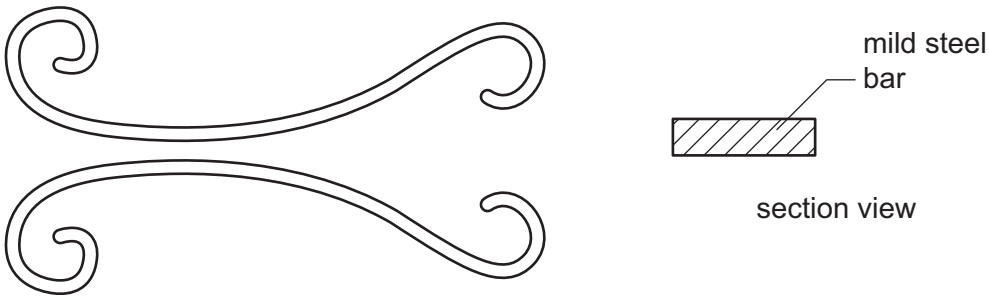

Fig. 7

brazing together two curved mild steel flat bars

(b)

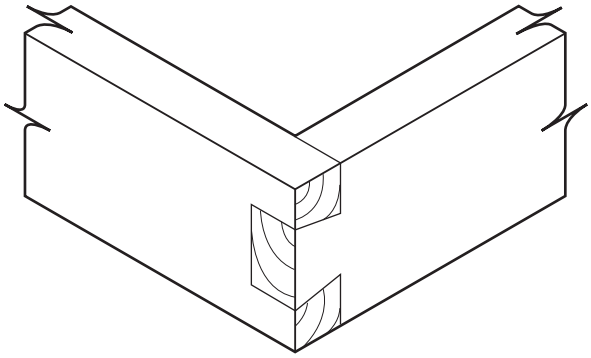

Fig. 8

cutting out a dovetail joint for a mahogany box

(c)

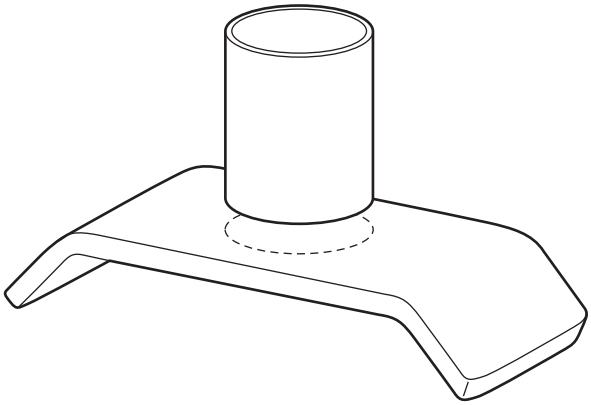

Fig. 9

bending and joining an acrylic base to an acrylic tube

[17]

16

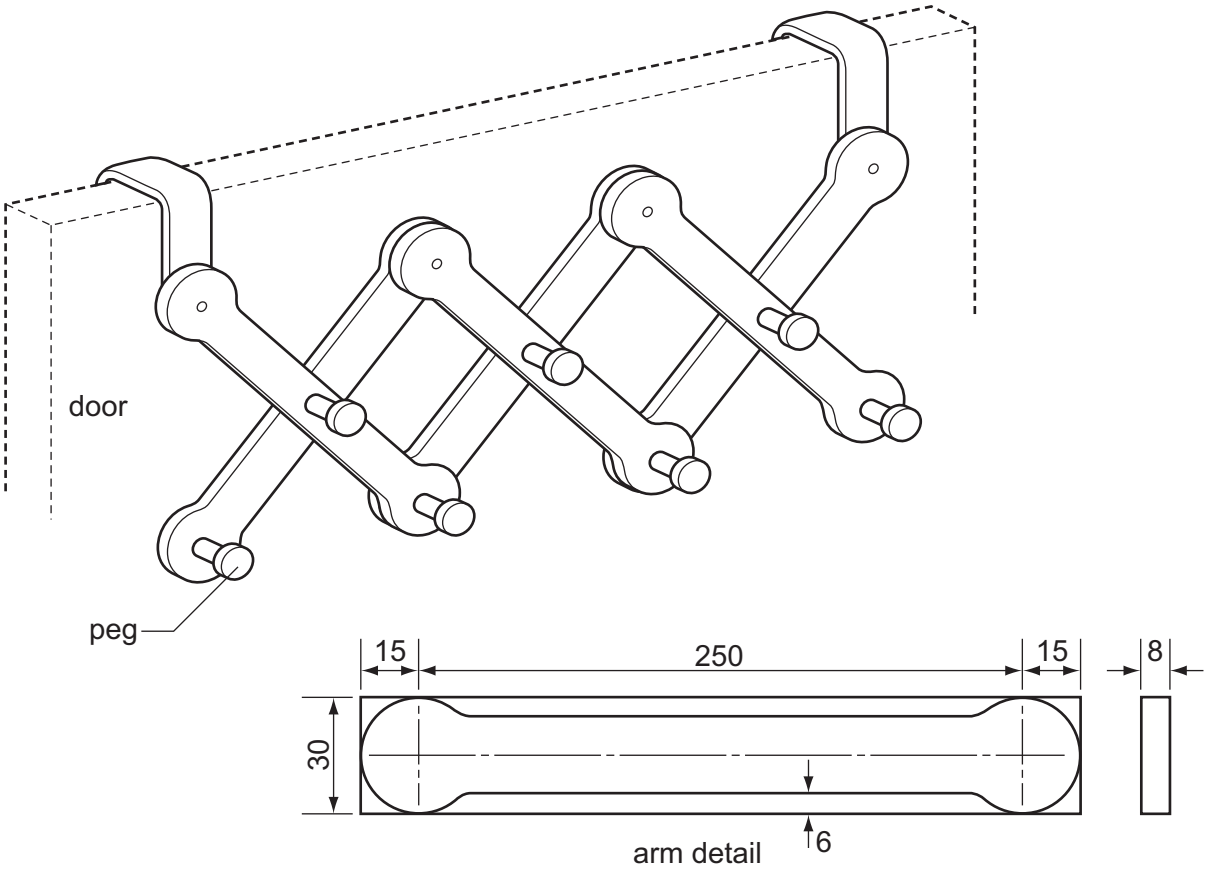

Fig. 10

Fig. 10 shows details of an adjustable rack, designed to fit doors of different widths.

(a) Choose a suitable material for the rack and suggest a method of joining the arms that would allow adjustment of the rack. [2]

(b) For the material chosen in **(a)**, describe the process of:

(i) marking out one arm;

(iii) cutting the arms to shape. [8]

(c) Using notes and sketches, describe how the pegs could be fitted to the rack. [7]

17 Many of the processes used in a workshop involve a potential hazard.

(a) Describe a workshop process that could cause the following:

(i) a skin hazard;

(ii) an eye hazard;

(iii) a breathing hazard. [6]

(b) Explain what special precautions or equipment could be used to overcome each of the hazards in **(a)**. [6]

(c) Using examples, explain how personal clothing, appearance and bad behaviour can affect safety in the workshop. [5]

© UCLES 2009

18

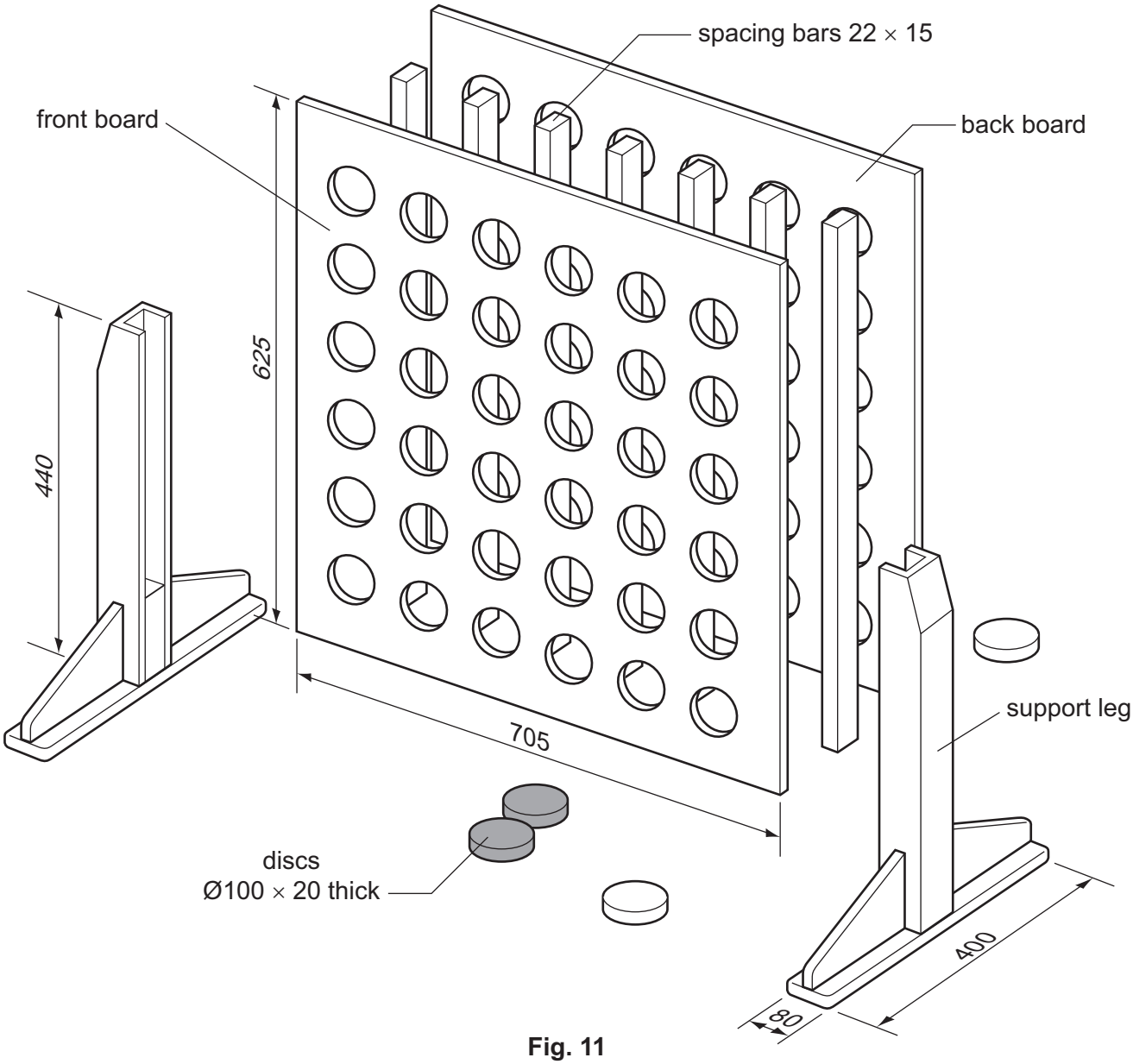

Fig. 11

An idea for an outdoor game is given in Fig. 11.

It is based on a game in which the players take it in turns to drop coloured discs into a frame. The holes in the board allow the players to see who can get four in a row.

(a) Identify suitable materials to be used for the named parts of the game. Describe, with the aid of sketches and notes, each of the folowing processes:

(i) supporting, holding and cutting out the Ø70 holes in the front and back boards of the frame; [5]

(ii) positioning and fixing the spacing bars to the front and back boards of the frame; [5]

(iii) making the support legs for the frame. [5]

(b) Design a simple method of supporting the discs at the bottom of the frame and releasing them once the game is ended. [2]

BLANK PAGE

Permission to reproduce items where third-party owned material protected by copyright is included has been sought and cleared where possible. Every reasonable effort has been made by the publisher (UCLES) to trace copyright holders, but if any items requiring clearance have unwittingly been included the publisher will be pleased to make amends at the earliest possible opportunity.

University of Cambridge International Examinations is part of the Cambridge Assessment Group. Cambridge Assessment is the brand name of University of Cambridge Local Examinations Syndicate (UCLES), which is itself a department of the University of Cambridge.