Cambridge International AS & A Level

Cambridge International Examinations
Cambridge International Advanced Subsidiary and Advanced Level

GEOGRAPHY **9696/11**

Paper 1 Core Geography **October/November 2015**

INSERT

3 hours

5076877152-I

READ THESE INSTRUCTIONS FIRST

This Insert contains all the Figures and the Photographs referred to in the questions.

This document consists of **7** printed pages and **1** blank page.

DC (AC/FD) 100335/2
© UCLES 2015

CAMBRIDGE International Examinations

[Turn over

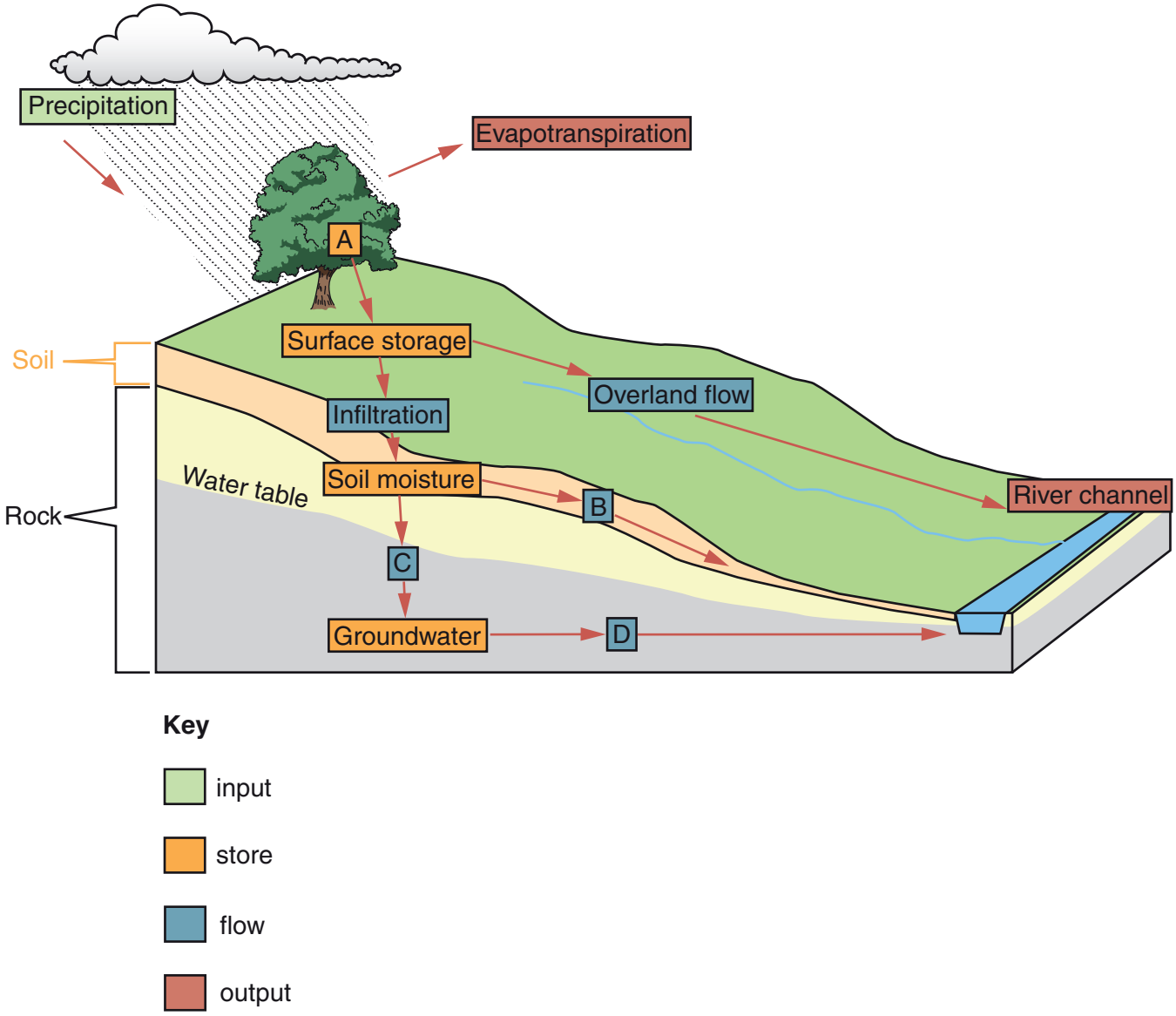

Fig. 1 for Question 1

The main features of the hydrological system of a drainage basin

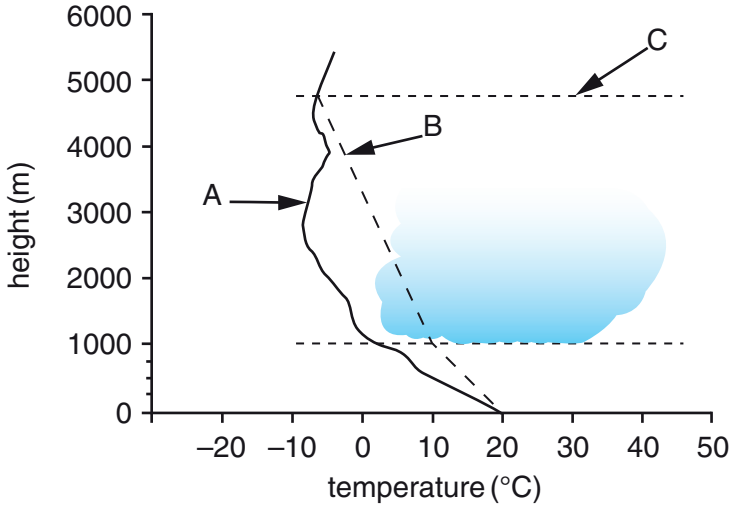

Fig. 2 for Question 2

Atmospheric lapse rates

Photograph A for Question 3

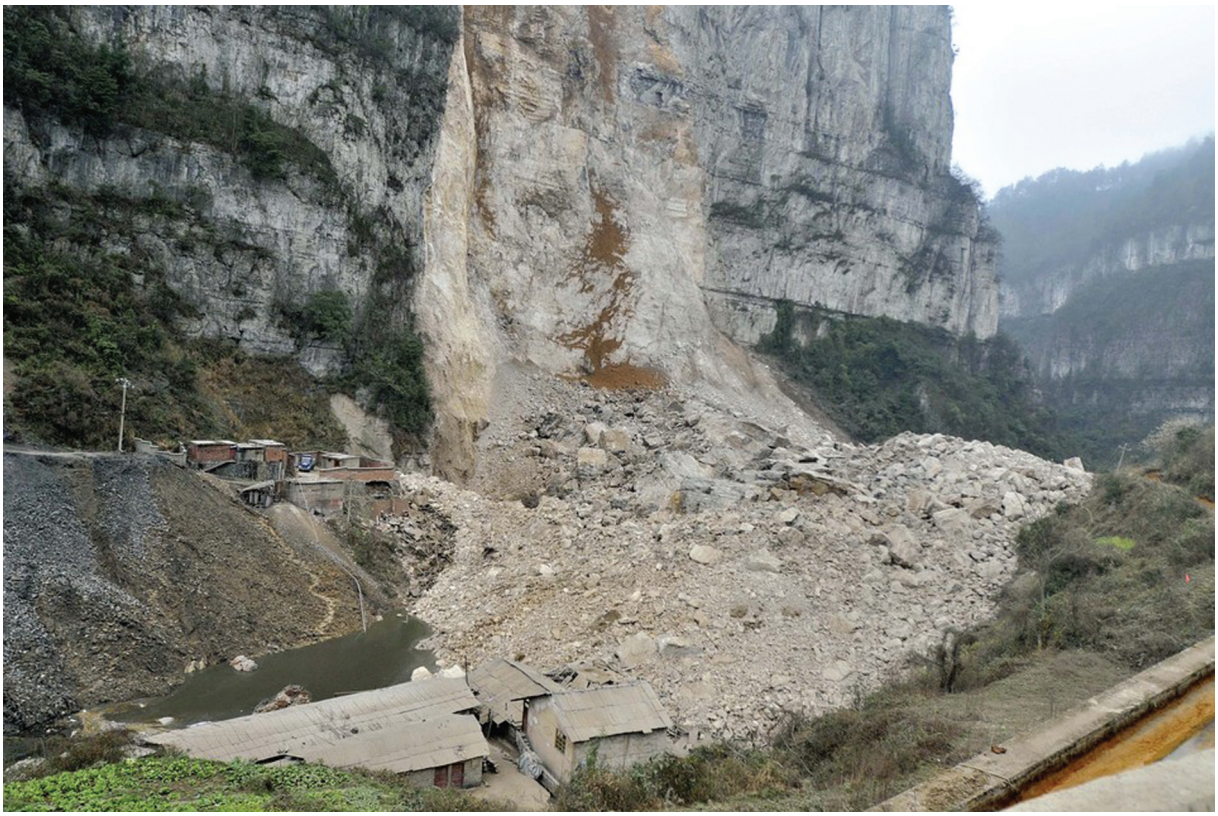

A large rock fall

© UCLES 2015

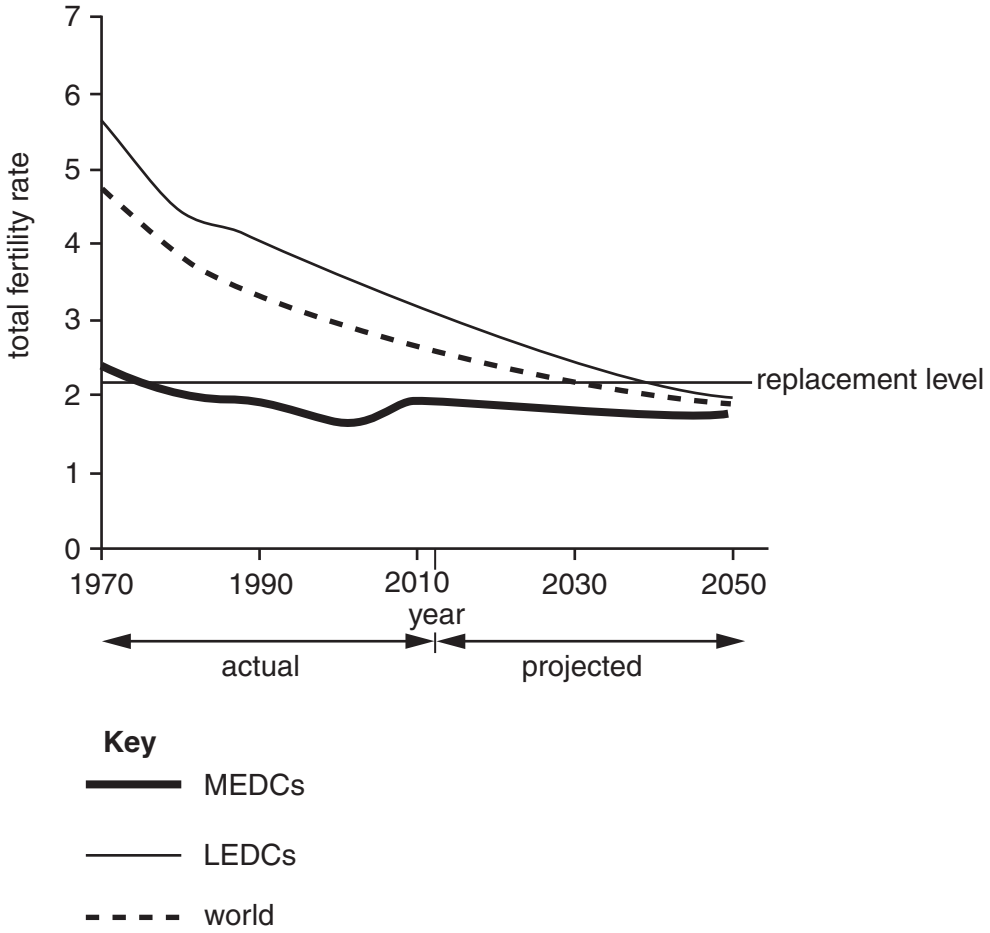

Fig. 3 for Question 4

Actual and projected total fertility rates for MEDCs, LEDCs and the world, 1970 to 2050

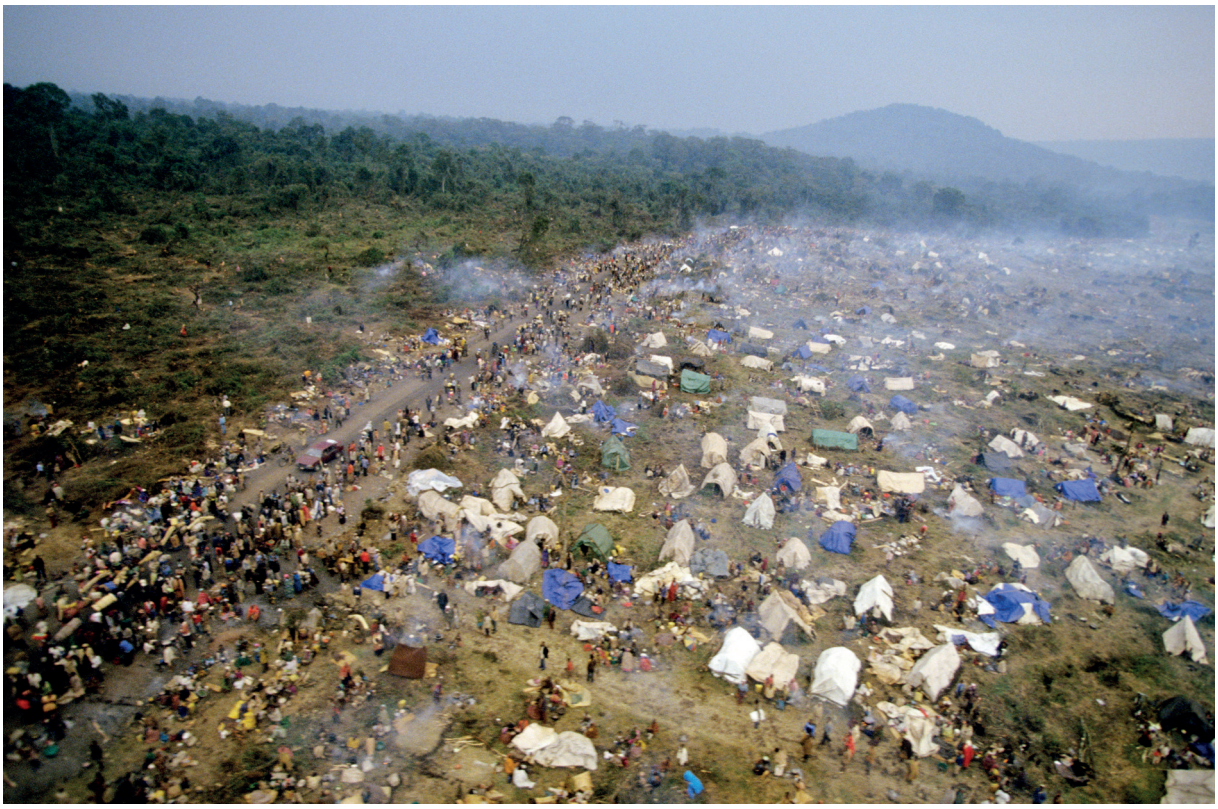

Photograph B for Question 5

A refugee camp in an LEDC

© UCLES 2015

Figs 4A and 4B for Question 6

Percentage urban population and city sizes in Asia and Oceania, 2011 and 2025 (projected)

Key

Percentage Urban

- 76–100%
- 51–75%
- 26–50%
- 0–25%

City Sizes

- 11 million or more
- 6–10 million
- 1–5 million

Fig. 4A

2011

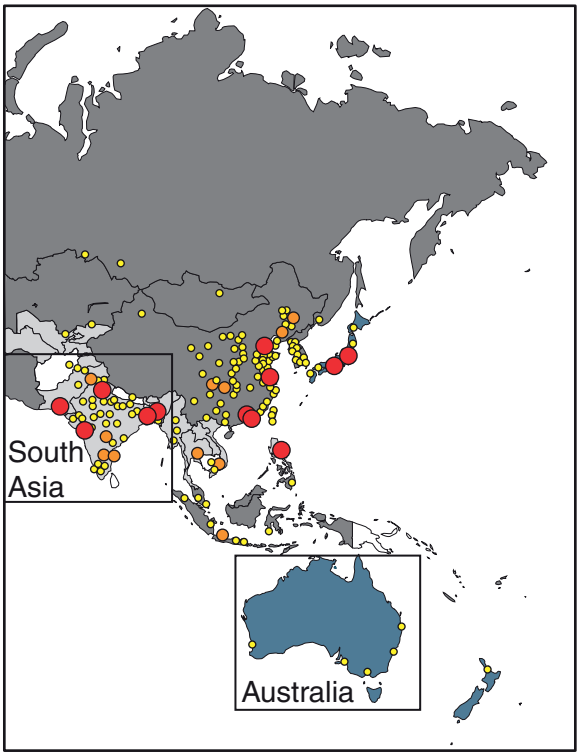

Fig. 4B

2025 (projected)

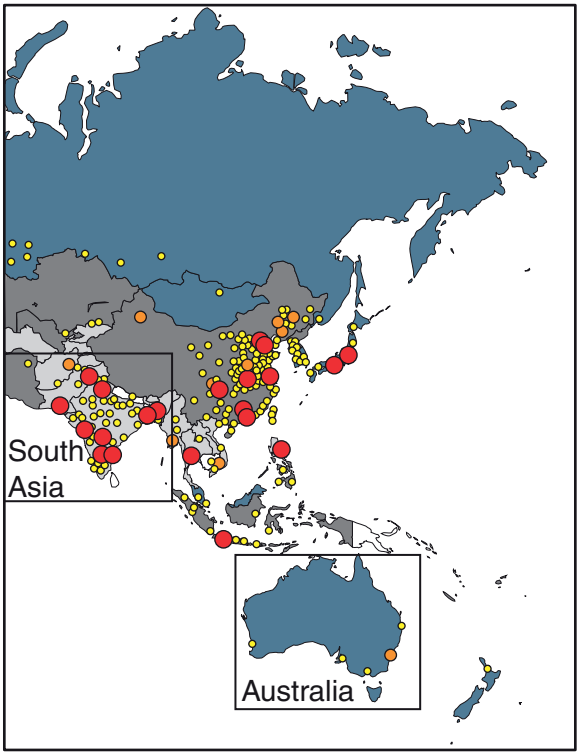

© UCLES 2015

BLANK PAGE

Permission to reproduce items where third-party owned material protected by copyright is included has been sought and cleared where possible. Every reasonable effort has been made by the publisher (UCLES) to trace copyright holders, but if any items requiring clearance have unwittingly been included, the publisher will be pleased to make amends at the earliest possible opportunity.

To avoid the issue of disclosure of answer-related information to candidates, all copyright acknowledgements are reproduced online in the Cambridge International Examinations Copyright Acknowledgements Booklet. This is produced for each series of examinations and is freely available to download at www.cie.org.uk after the live examination series.

Cambridge International Examinations is part of the Cambridge Assessment Group. Cambridge Assessment is the brand name of University of Cambridge Local Examinations Syndicate (UCLES), which is itself a department of the University of Cambridge.

© UCLES 2015